Music Theory Academy

Total score:

/15

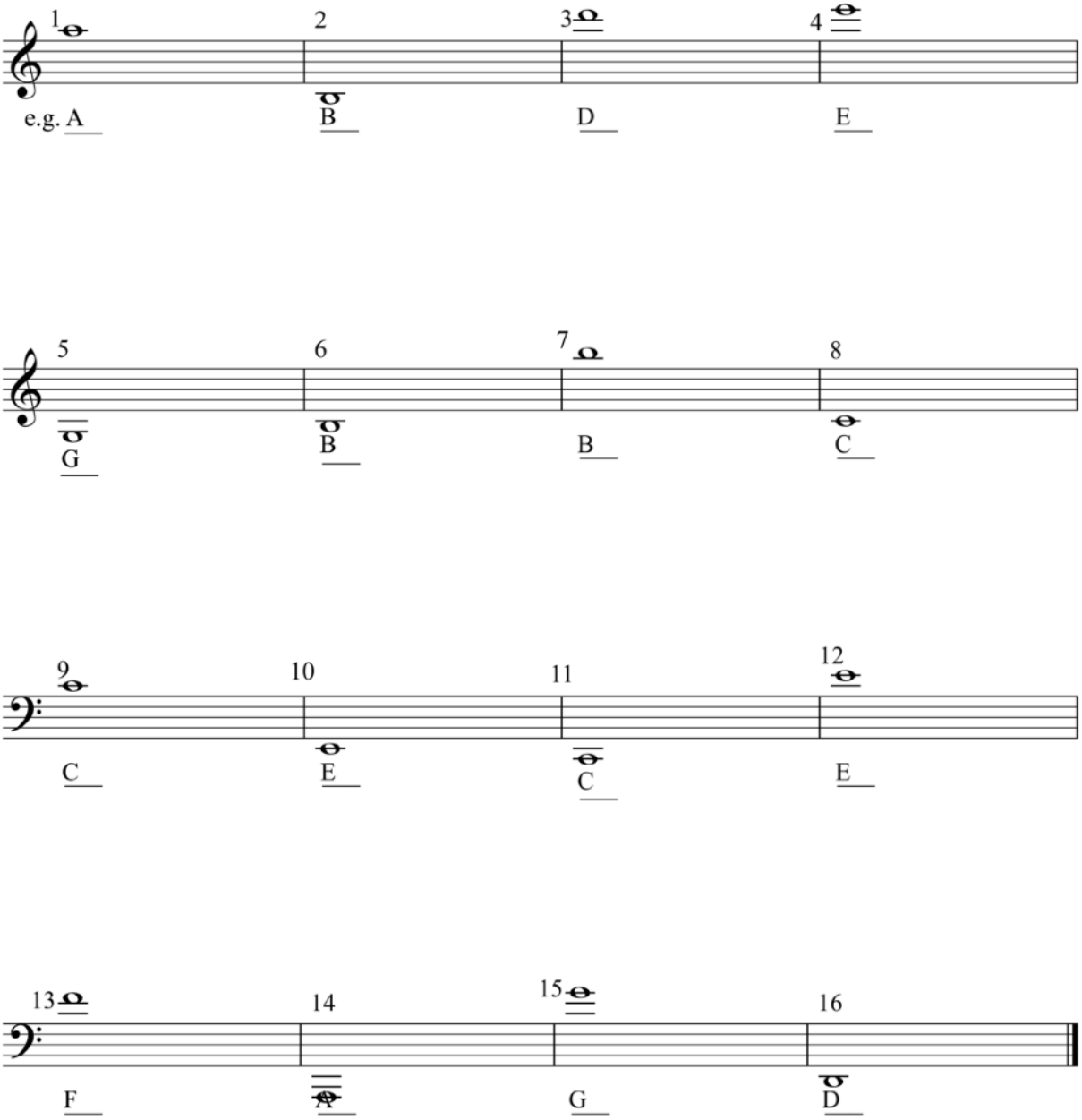

Write the note name under each note (remember to look at the clef)

www.musictheoryacademy.com