Music Theory Academy

3.

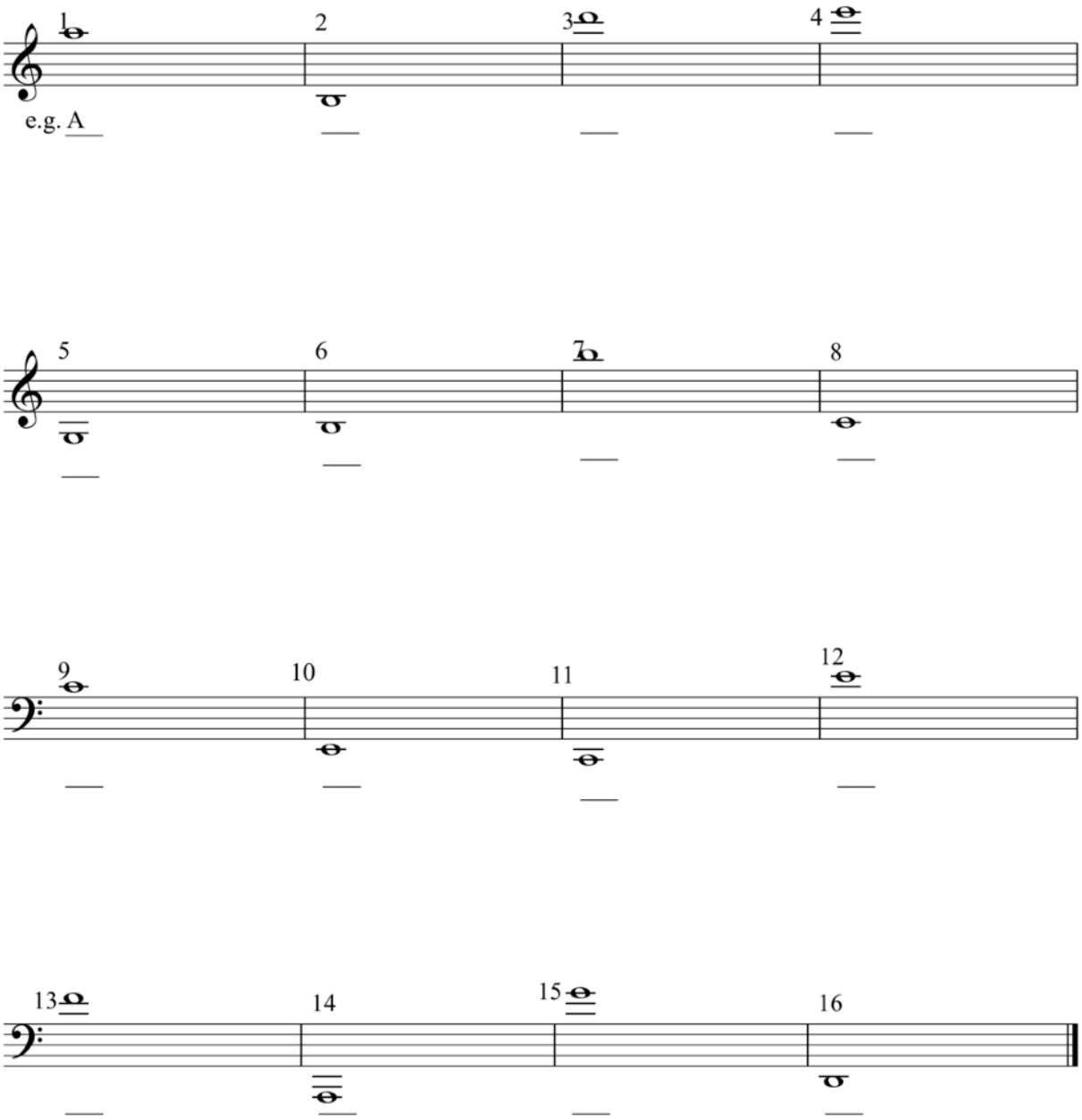

Ledger Lines

Total score: /15

Write the note name under each note (remember to look at the clefs)